1c) APRIL 14th **ASSIGNMENT #2**

earlhaig.ca> departments> music> music download> Mr Kettle> 1) Band> 2) AMI1O1> 03) THEORY>4) Time Signatures> 1c) Worksheet

Don't forget to click **ENABLE EDITING** at top of the page submit to turnitin.com

Time Signatures

The *time signature* is indicated at the beginning of a piece of music by two numbers, one above the other.

$\frac{2}{4}$ $\frac{6}{8}$ When there is a **1, 2 or 4 at the bottom**, the **top number** represents the **number of beats** in a bar. However, when there is an **8 at the bottom**, the **top numbers 6, 9 or 12 must be divided by 3** to get the number of beats. $\frac{6}{8}$ has two beats (6÷ 3= 2 beats) because **8** is at the bottom.

6 represents a part of a beat called a **pulse.**

$\frac{6}{8}$ is different because the 6 represents 6 pulses not beats (pulse is a smaller division of beat).

In $\frac{6}{8}$ there are **2 beats** and each beat has **3 pulses** (2 beats x 3 pulses = 6 pulses)

KNOW /25

A. In the examples given, tell how many beats are in each bar.

1. $\frac{4}{4}$ ☐ beats in each bar
2. $\frac{6}{8}$ ☐ beats in each bar
3. $\frac{7}{4}$ ☐ beats in each bar
4. $\frac{9}{4}$ ☐ beats in each bar
5. $\frac{5}{1}$ ☐ **beats in each bar**
6. $\frac{6}{2}$ ☐ **beats in each bar**
7. $\frac{3}{8}$ ☐ **beats in each bar**
8. $\frac{13}{4}$ ☐ **beats in each bar**
9. $\frac{4}{1}$ ☐ **beats in each bar**
10. $\frac{5}{8}$ ☐ **beats in each bar**

THINK /25

Explain how many beats there are in these time signatures: (Use font size 12)

$\frac{5}{8}$ _____

_____

$\frac{7}{4}$ _____

_____

$\frac{9}{8}$ _____

_____

APPLY /25	COMMUNICATE /25

$\frac{2}{4}$ The bottom number tells what kind of note gets one beat.

A 4 on the bottom indicates that the quarter note (♩) gets one beat.

A 2 on the bottom indicates that the half note (𝅗𝅥) gets one beat.

An 8 on the bottom indicates that the eighth note (♪) gets one beat. **or one pulse.**

A 16 on the bottom indicates that the sixteenth note (𝅘𝅥𝅯) gets one beat. **or one pulse.**

B. In the examples below, tell what kind of note gets one beat and draw the note. The first example is done for you.

$\frac{3}{8}$ A(n) eighth note ♪ gets one beat.

𝅝	𝅗𝅥	♩	♪	𝅘𝅥𝅯	

Copy and paste into right hand boxes

If you cannot see notes here find your Own on the internet to copy and paste.

1. $\frac{2}{16}$ The _____ note ____ gets one beat.
2. $\frac{4}{4}$ The _____ note ____ gets one beat.
3. $\frac{2}{2}$ The _____ note ____ gets one beat.
4. $\frac{5}{4}$ The _____ note ____ gets one beat.
5. $\frac{3}{2}$ The _____ note ____ gets one beat.
6. $\frac{4}{1}$ The _____ note ____ gets one beat.